This the sheet we will give the students to label.

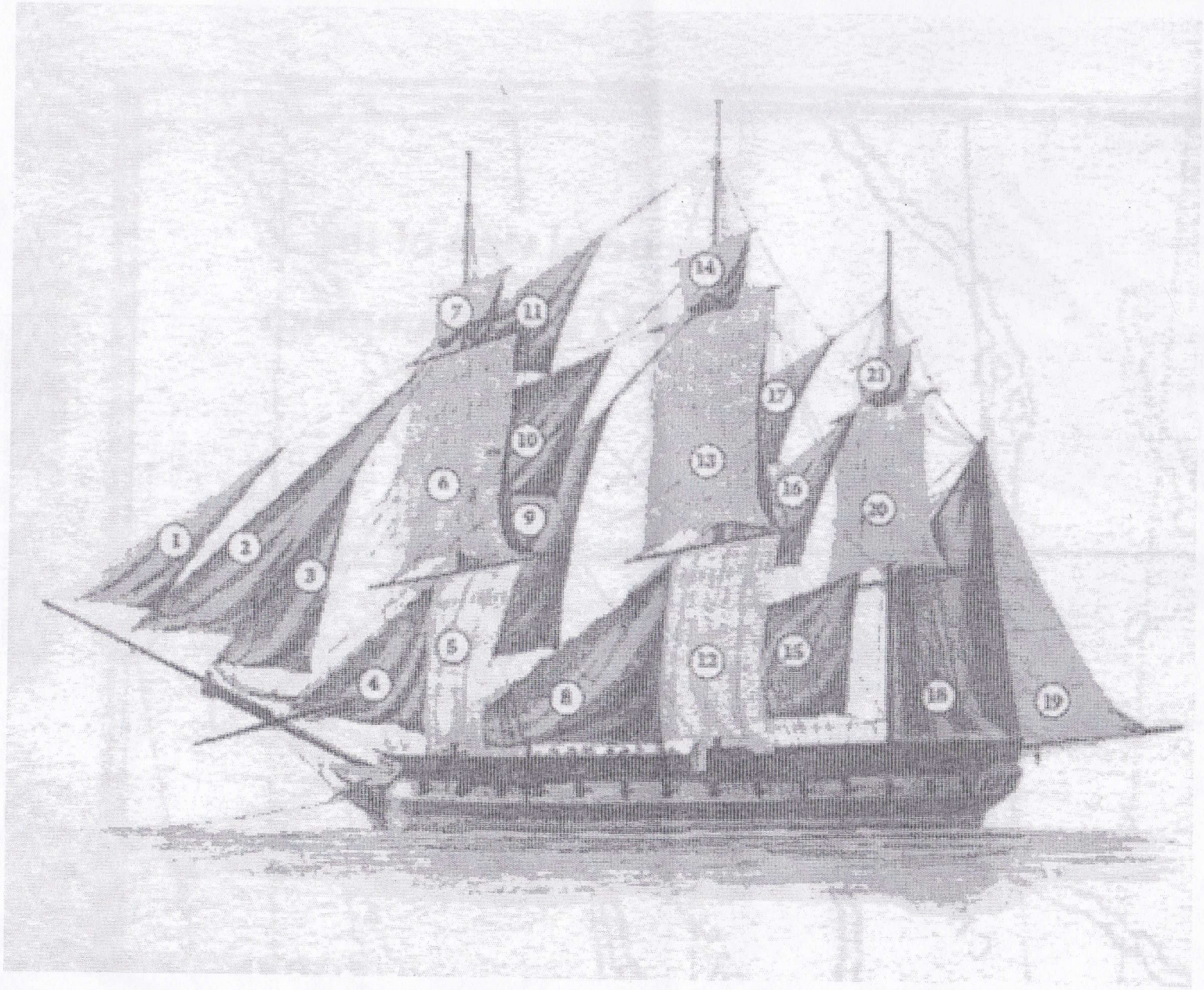

This is our answer key.

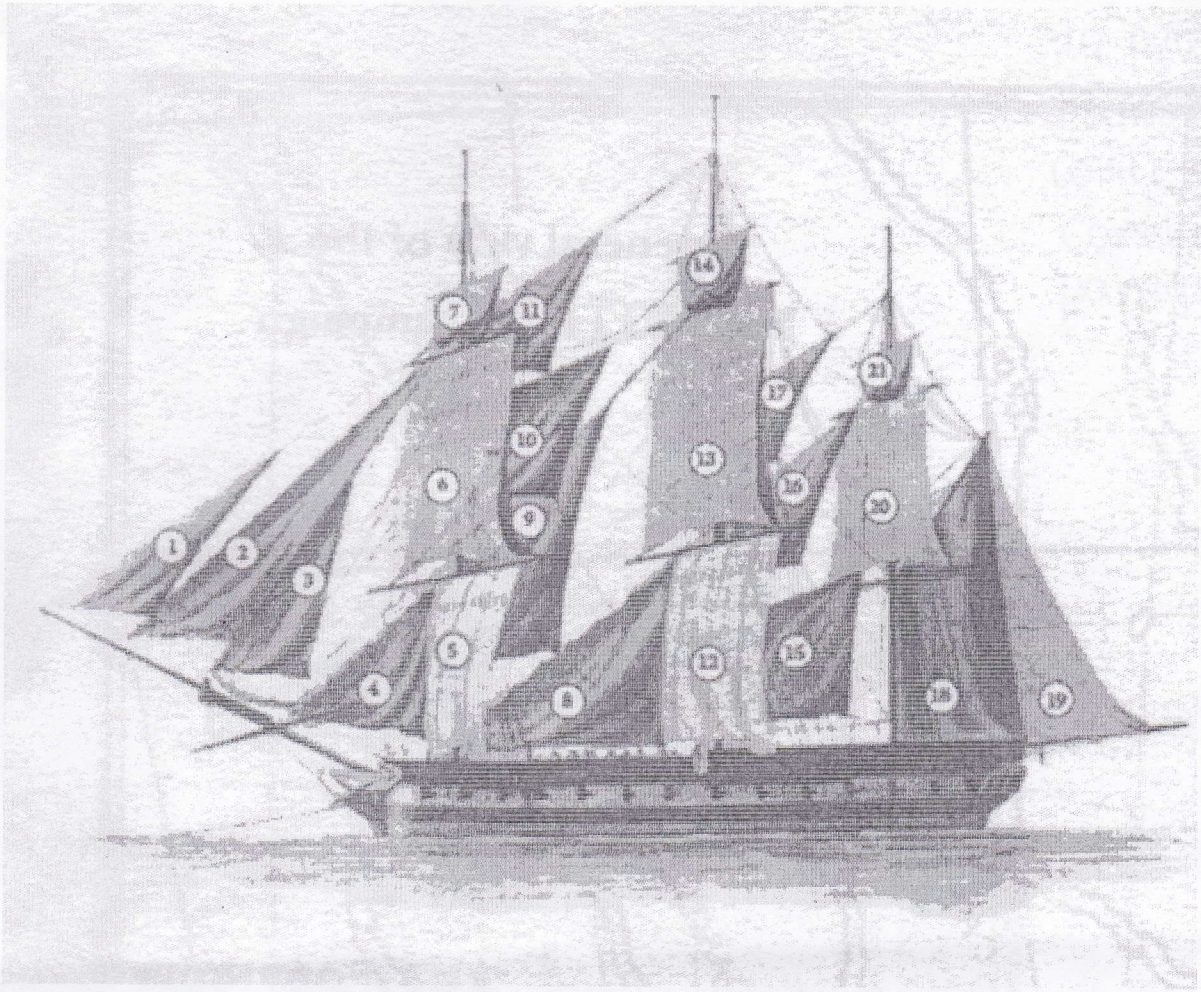


1.Flying jib
2. Jib
3. Fore topmast staysail
4. Fore staysail
5. Foresail or Fore course
6. Fore topsail
7. Fore topgallant
8. Main staysail
9. Main topmast staysail
10. Middle staysail
11. Main topgallant staysail
12. Mainsail or Main course
13. Main topsail
14. Main topgallant
15. Mizzen staysail
16. Mizzen topmast staysail
17. Mizzen topgallant staysail
18. Mizzen sail
19. Spanker
20. Mizzen topsail
21. Mizzen topgallant

Staysails are sails rigged from the mast 'stays' - heavy lines that run fore and aft supporting the various masts.

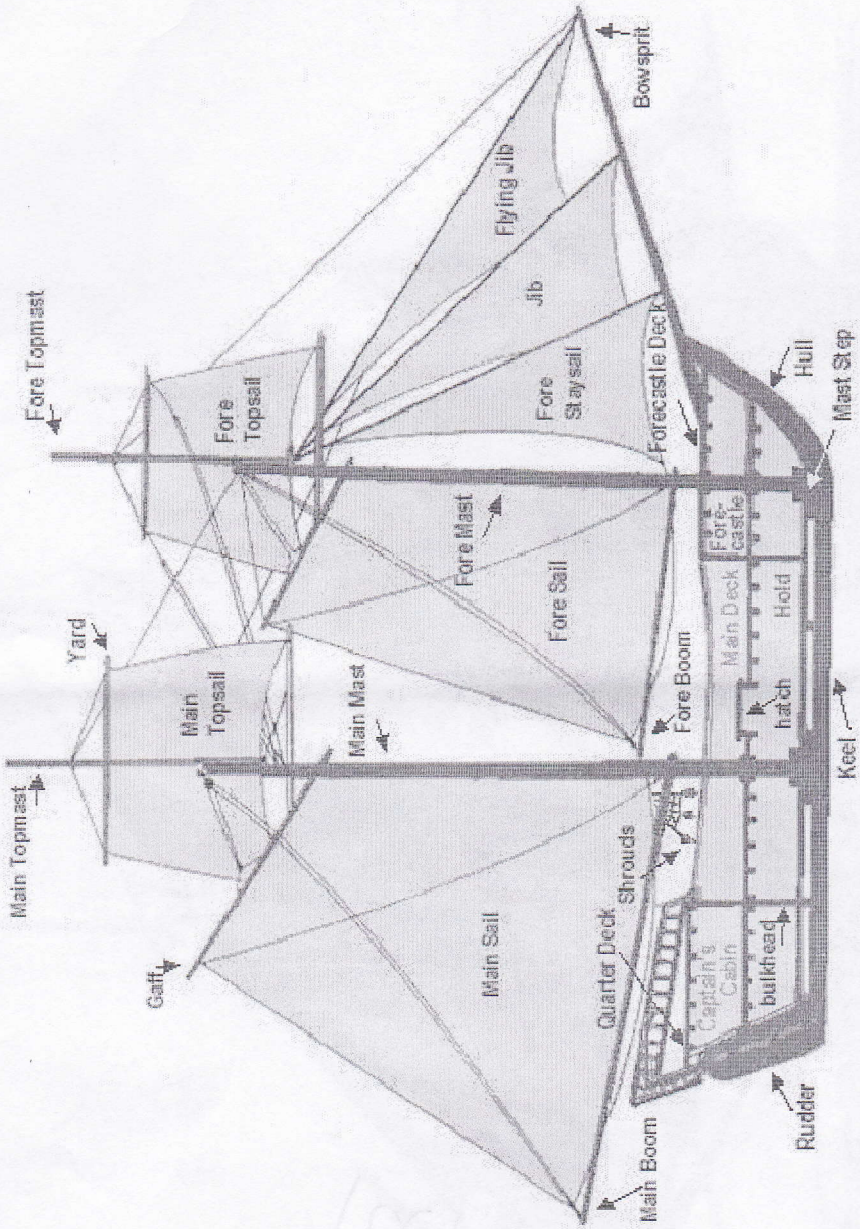

This is what we will give them to put in their books and to write their Conclusion paragraph.